RODEA 5 KOALAS

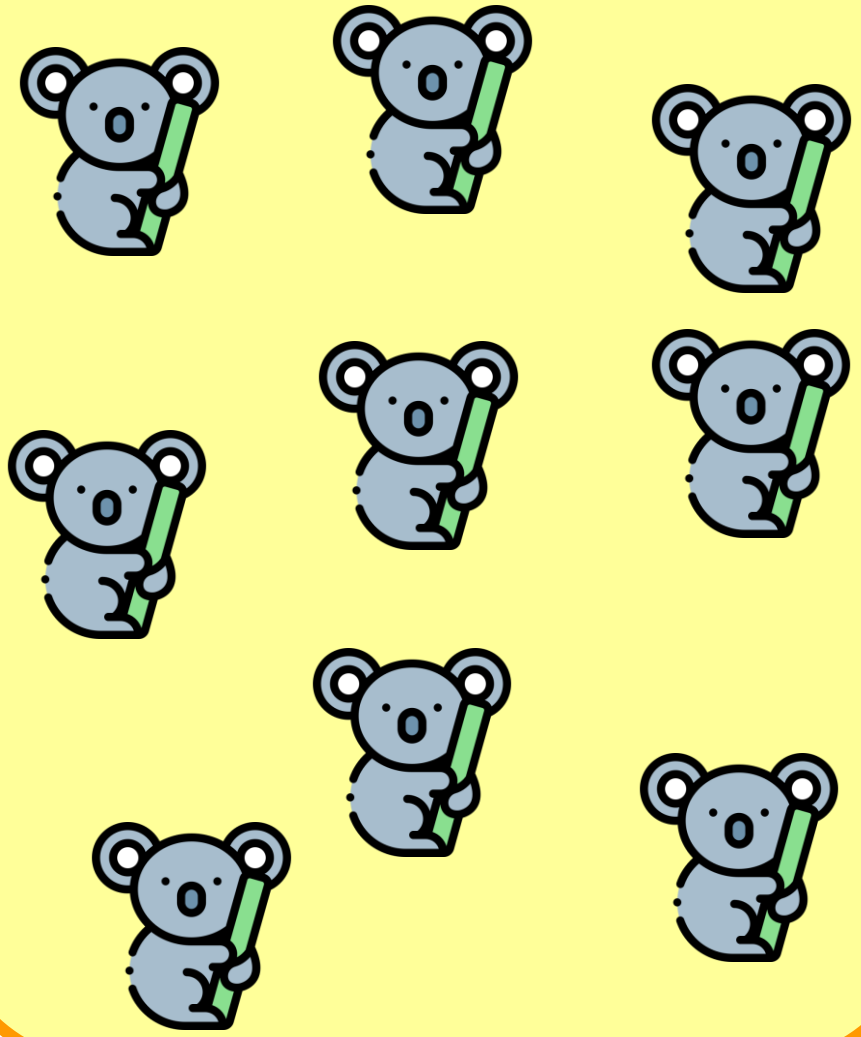

RODEA 3 VACAS

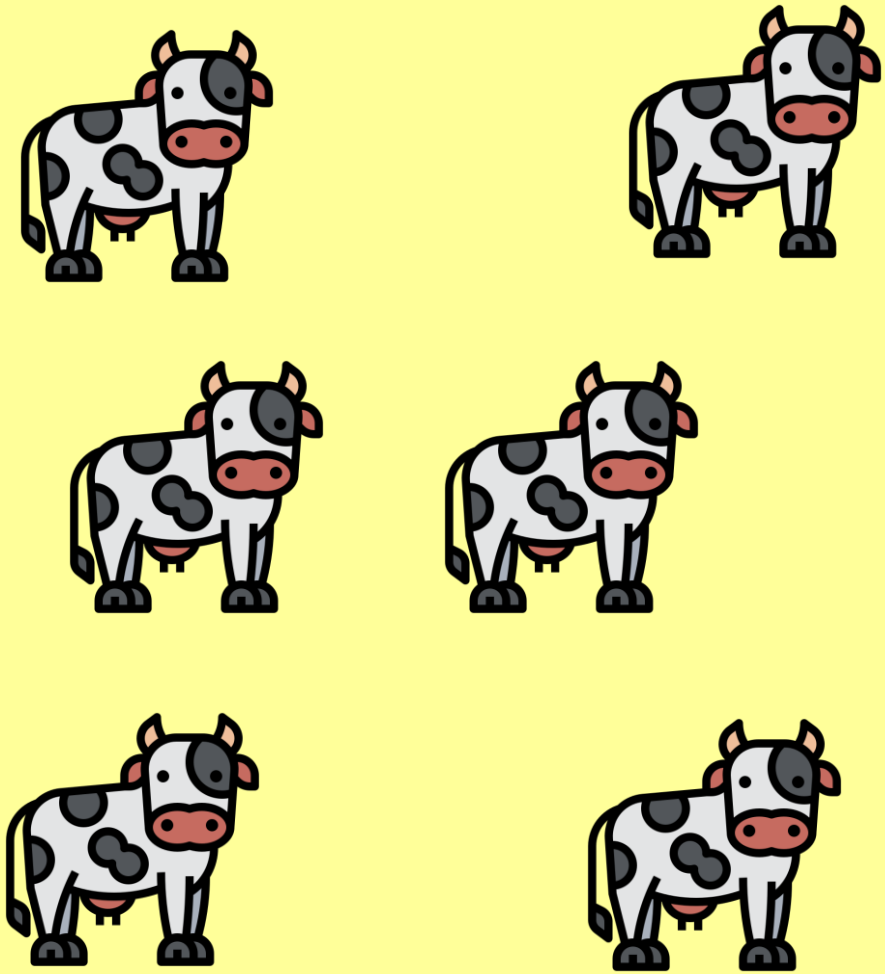

RODEAMOS 4 Y 2

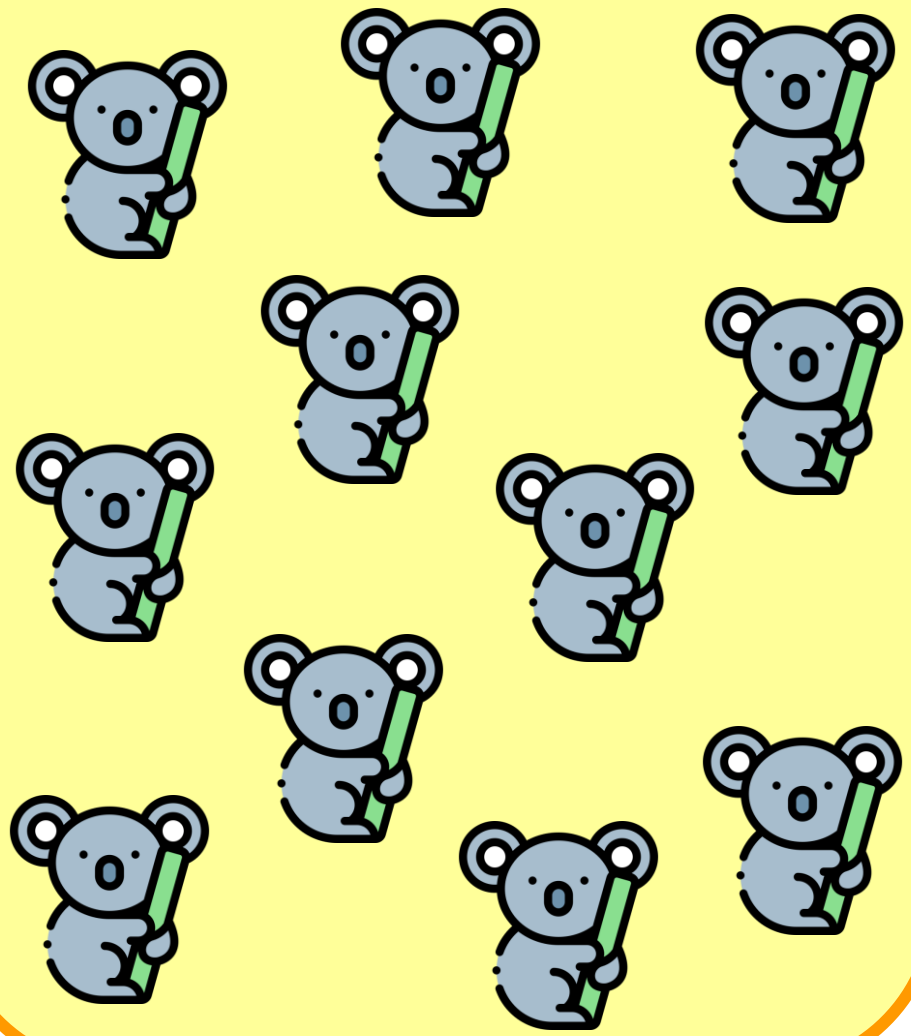

TACHAMOS 4

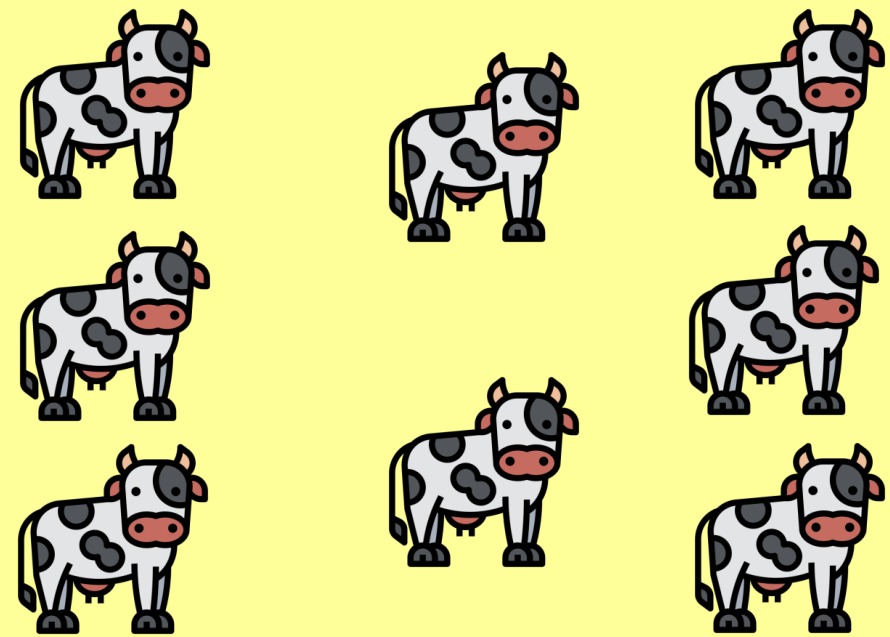

8 - 4 = ☐